Essential Skills 27

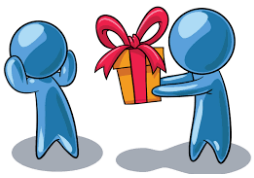

The questions in this series of worksheets appear frequently.

These are the GIFTS you must take to succeed

Pythagoras in Circles (Calculator)

Calculate x:

1.

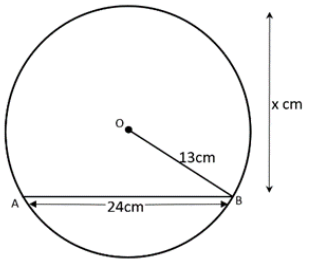

2.

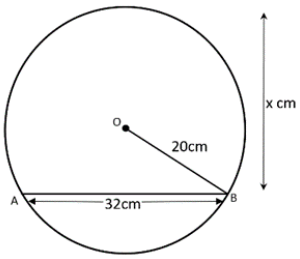

3.

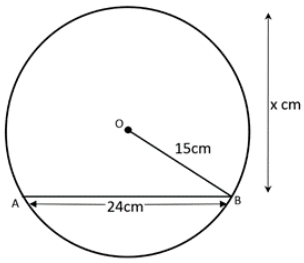

4.

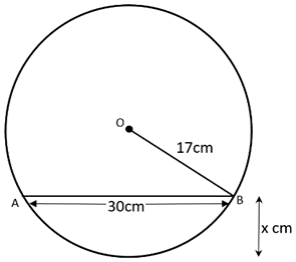

5.

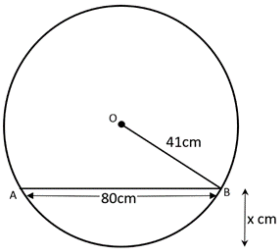

6.

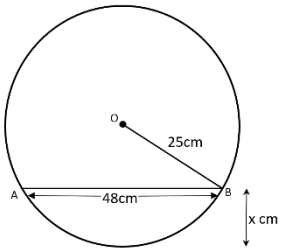

7.

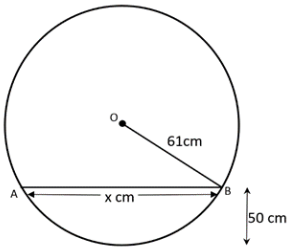

8.

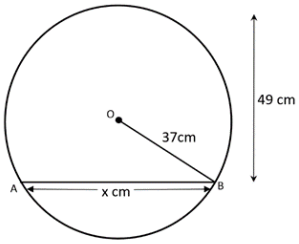

9.

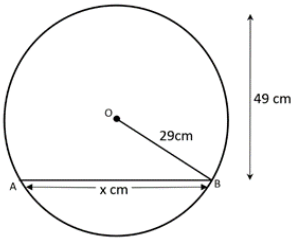

APPLYING QUESTION

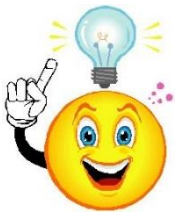

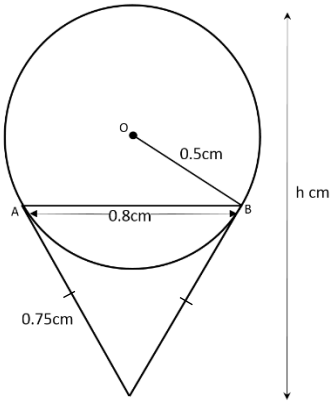

A pendant is designed as shown in the diagram.

Calculate its total height.